Adı: _____ Tarih _____

# Onluk ve Birlikleri Gruplara Ayırma-1

Aşağıda modellenen sayıları örnekteki gibi tabloda gösteriniz. Sayıların okunuşlarını yazınız.

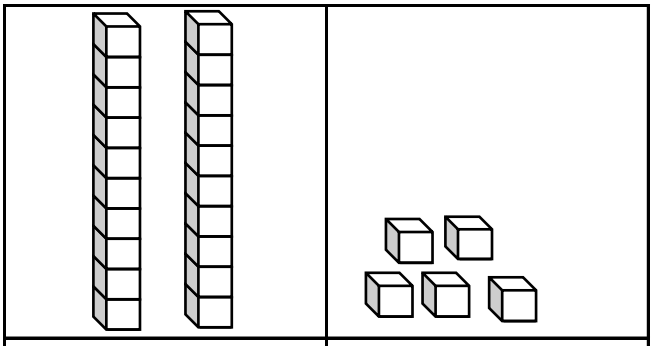

| | |
|---|---|
| 2 Onluk | 5 Birlik |
| 20 | 5 |

Yirmi beş

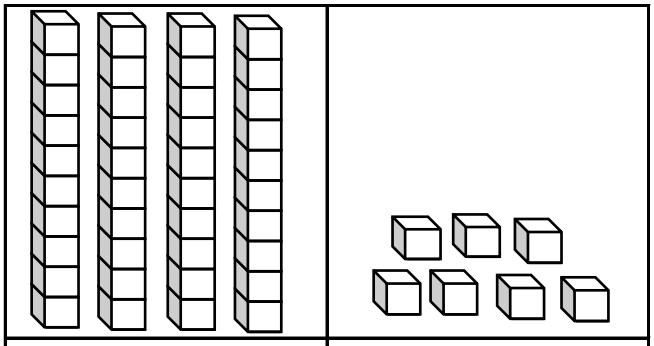

| | |
|---|---|
| Onluk | Birlik |
| | |

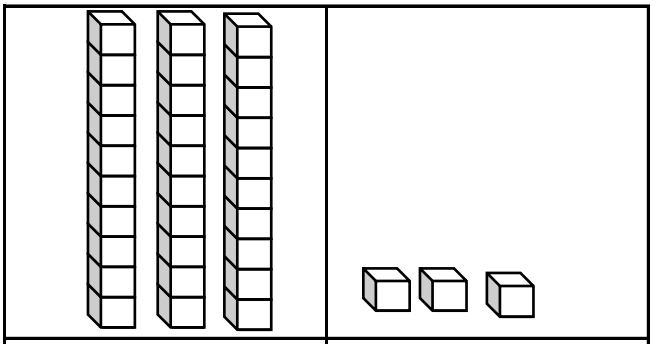

| | |
|---|---|
| Onluk | Birlik |
| | |

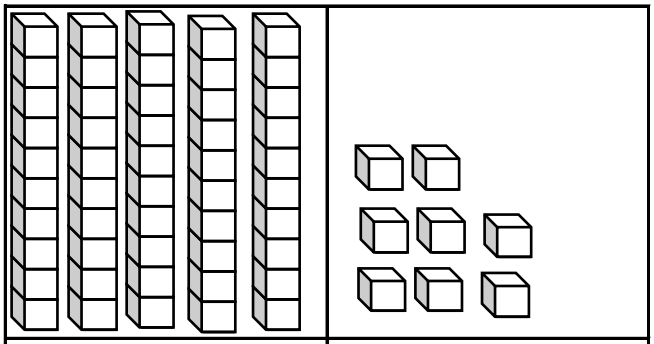

| | |
|---|---|
| Onluk | Birlik |
| | |

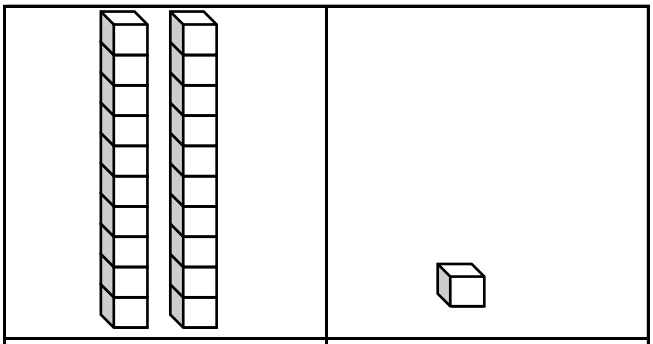

| | |
|---|---|
| Onluk | Birlik |
| | |

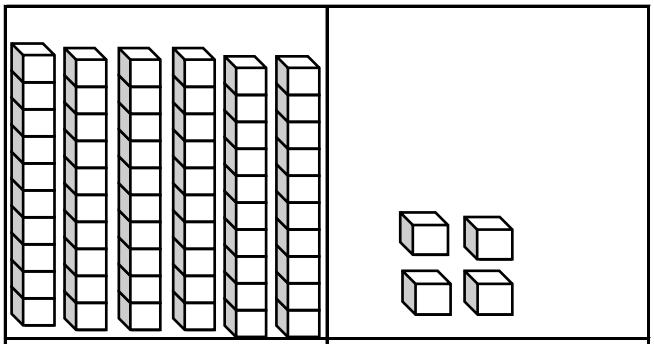

| | |
|---|---|
| Onluk | Birlik |
| | |

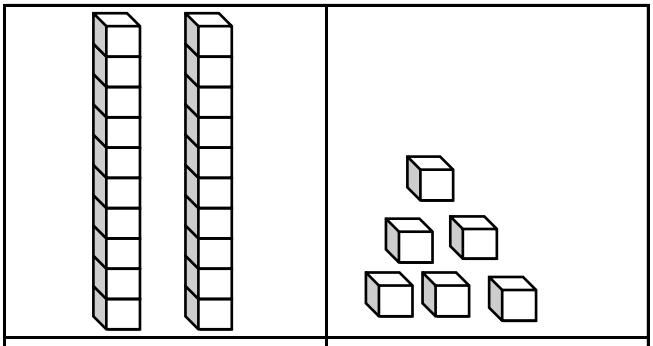

| Onluk | Birlik |
|---|---|
| | |

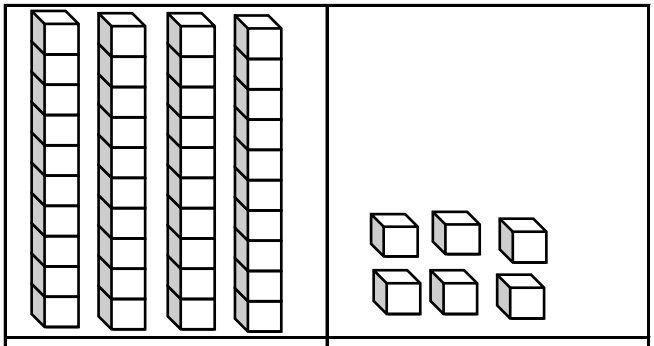

| Onluk | Birlik |
|---|---|
| | |

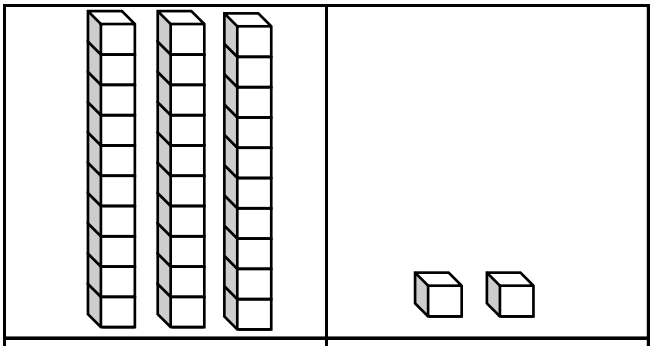

| Onluk | Birlik |
|---|---|
| | |

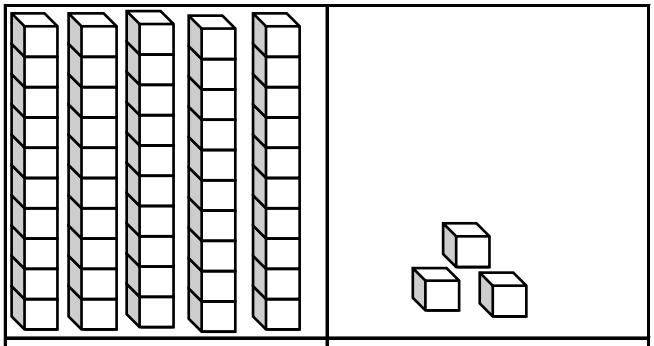

| Onluk | Birlik |
|---|---|
| | |

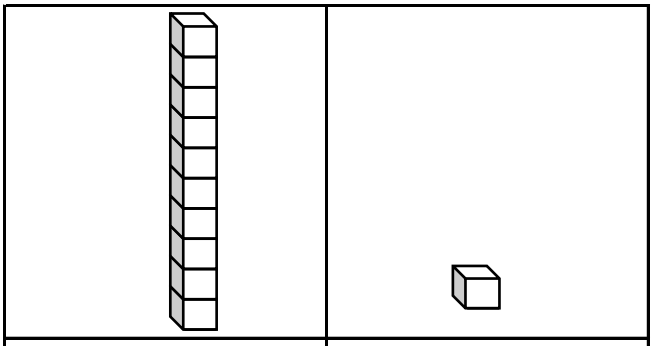

| Onluk | Birlik |
|---|---|
| | |

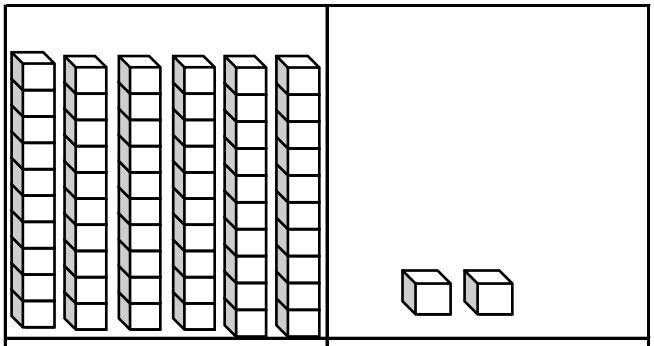

| Onluk | Birlik |
|---|---|
| | |